NAME _____ DATE _____

MORE OR LESS

Write the number. Draw extra circles or cross off (X) to show your answer.

1)

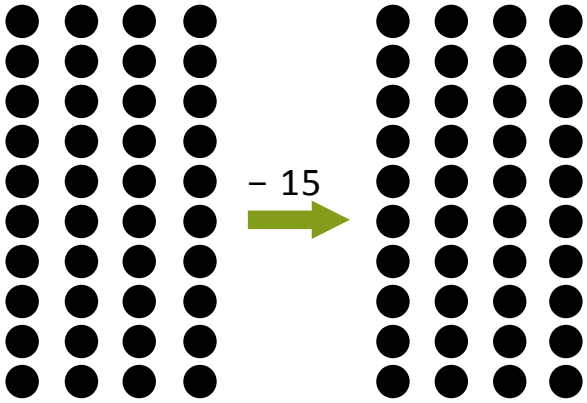

15 less than 40 is ____

2)

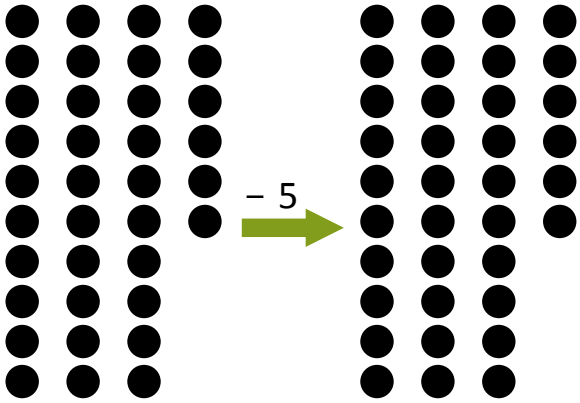

5 less than 36 is ____

3)

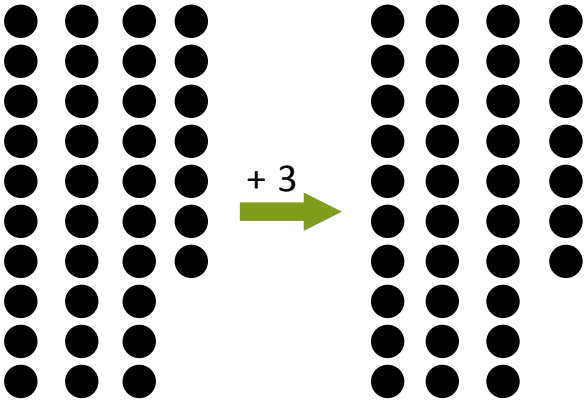

3 more than 37 is ____

4)

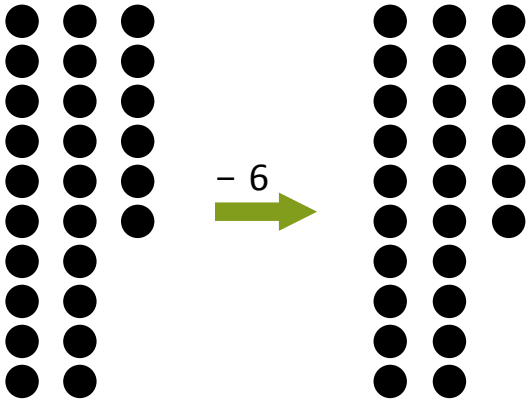

6 less than 26 is ____

5)

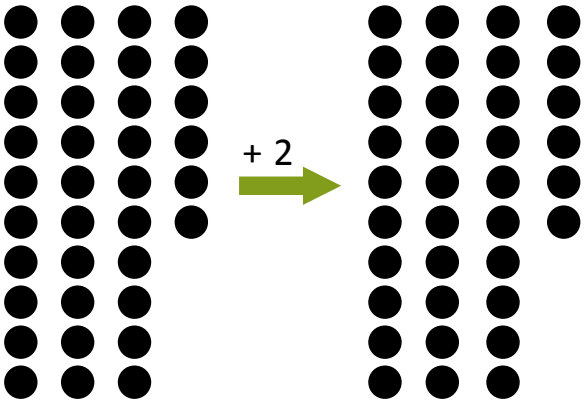

2 more than 36 is ____

6)

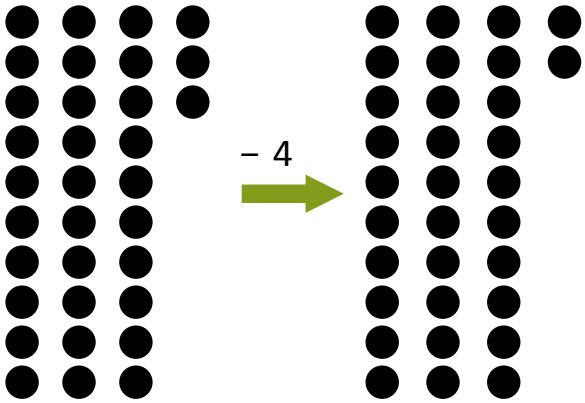

4 less than 32 is ____

edubuzzkids.com © 2013. All Rights Reserved.